Orthocenter Problem

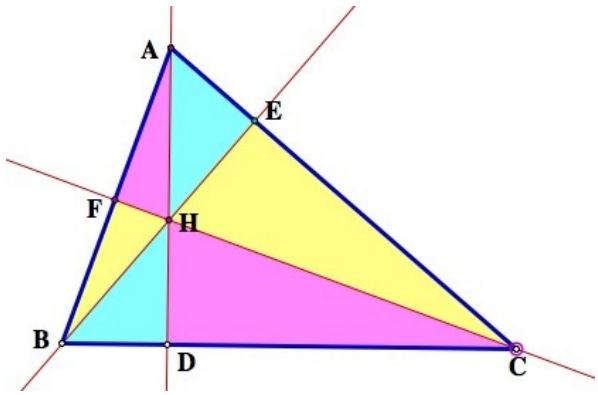

Problem: Given acute triangle ABC. Construct the Orthocenter H. Let points D, E, and F be the feet of the perpendiculars from A, B, and C respectively.

Prove:

1) $\frac{HD}{AD} + \frac{HE}{BE} + \frac{HF}{CF} = 1$ and

2) $\frac{AH}{AD} + \frac{BH}{BE} + \frac{CH}{CF} = 2$

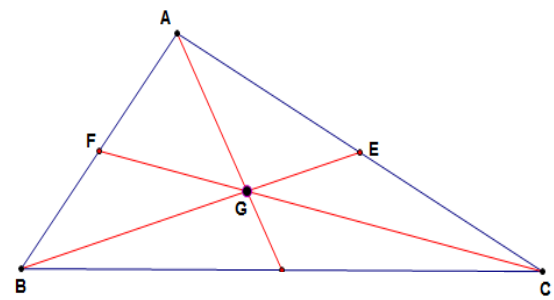

Solution: In Ceva's Theorem, we have proved that, In any triangle ΔABC, the cevians AD, BE, CF are concurrent if and only if

$$\frac{BD}{DC} \cdot \frac{CE}{EA} \cdot \frac{AF}{FB} = 1$$

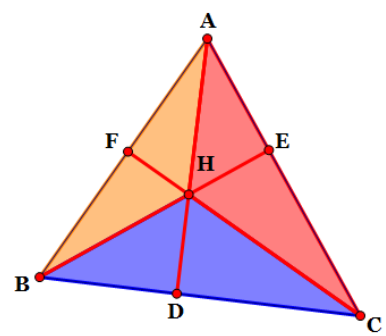

Now let's consider triangle ABC and its altitudes, AD, BE, and CF. These segments appear to be concurrent at point H. Applying Ceva's Theorem to this case gives:

AD, BE, and CF are concurrent if $\frac{AF}{FB} \cdot \frac{BD}{DC} \cdot \frac{CE}{EA} = 1$. Additionally, based on the similar triangles, we can conclude that

$$\Delta AFC \approx \Delta AEB \Longrightarrow \frac{AF}{AE} = \frac{AC}{AB}$$

$$\Delta ABD \approx \Delta BCF \Longrightarrow \frac{BD}{FB} = \frac{AB}{BC}$$

$$\Delta CAD \approx \Delta BCE \Longrightarrow \frac{CE}{CD} = \frac{BC}{AC}$$

By multiplying the equations above, we get $\frac{AF}{AE} \cdot \frac{BD}{FB} \cdot \frac{CE}{CD} = \frac{AC}{AB} \cdot \frac{AB}{BC} \cdot \frac{BC}{AC} = 1$. Hence, by Ceva's Theorem, H is the point of concurrency of the altitudes of ΔABC.

First Proof:

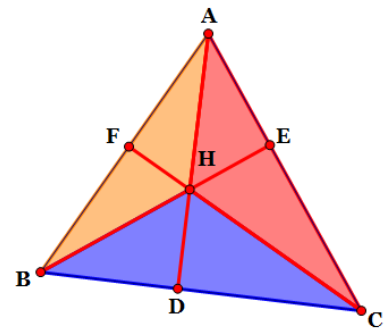

Given ΔABC with orthocenter H. Let points D, E, and F be the feet of the altitudes from A, B, and C respectively. We need to prove that $\frac{HD}{AD} + \frac{HE}{BE} + \frac{HF}{CF} = 1$

Let's consider the colored triangle here. We know that the area of a triangle is $\frac{1}{2} \times base \times height$. For each triangle, the height is the numerator of the statement: $HF\ in\ \Delta ABH$, $HD\ in\ \Delta BCH$, and $HE\ in\ \Delta CAH$. Similarly the denominator of the statement, each represent the height of the ΔABC.

So, $\frac{1}{2} \cdot BE \cdot AC$, will give us the area of ΔABC. Similar conclusions could be made for other two cases as well. This all suggests that we ought to consider the ratios of the areas of each of the small triangles to the area of ΔABC. Notice that if we add the areas of all the small triangles, it will equal the area of the large triangle. Thus our ratios should add up to one:

$$1 = \frac{area\Delta ABH + area\Delta ACH + area\Delta BCH}{area\Delta ABC}$$

$$= \frac{\frac{1}{2} \cdot HF \cdot AB + \frac{1}{2} \cdot HE \cdot AC + \frac{1}{2} \cdot HD \cdot BC}{area\Delta ABC}$$

$$= \frac{\frac{1}{2} \cdot HF \cdot AB}{\frac{1}{2} \cdot CF \cdot AB} + \frac{\frac{1}{2} \cdot HE \cdot AC}{\frac{1}{2} \cdot BE \cdot AC} + \frac{\frac{1}{2} \cdot HD \cdot BC}{\frac{1}{2} \cdot AD \cdot BC}$$

$$= \frac{HF}{CF} + \frac{HE}{BE} + \frac{HD}{AD}$$

Second Proof:

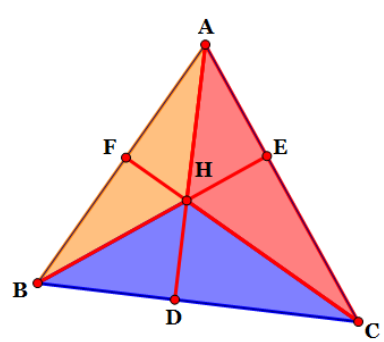

Given ΔABC with orthocenter H. Let points D, E, and F be the feet of the altitudes from A, B, and C respectively. We need to prove that

$$\frac{AH}{AD} + \frac{BH}{BE} + \frac{CH}{CF} = 2$$

Now, $\frac{AH}{AD} + \frac{BH}{BE} + \frac{CH}{CF} = \frac{AD-HD}{AD} + \frac{BE-HE}{BE} + \frac{CF-HF}{CF}$

$$= \frac{AD}{AD} - \frac{HD}{AD} + \frac{BE}{BE} - \frac{HE}{BE} + \frac{CF}{CF} - \frac{HF}{CF}$$

$$=3 - \left(\frac{HD}{AD} + \frac{HE}{BE} + \frac{HF}{CF}\right) = 3 - 1 = 2$$